Tier 2 Day 1

Name_____Date_____Hour_____

Show your work on a separate sheet of paper.

1.

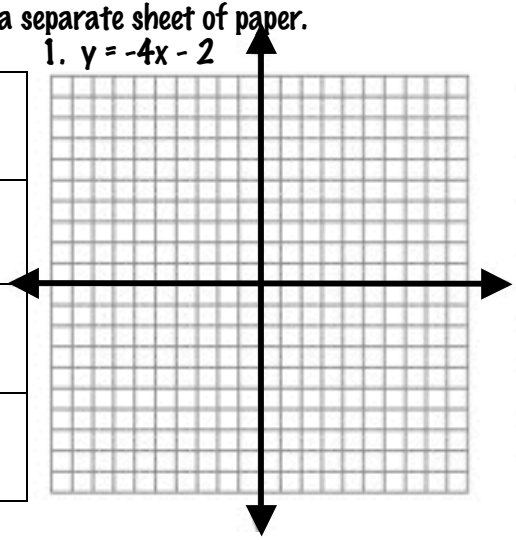

$y = -4x - 2$

x	y
-2	
0	
2	

2.

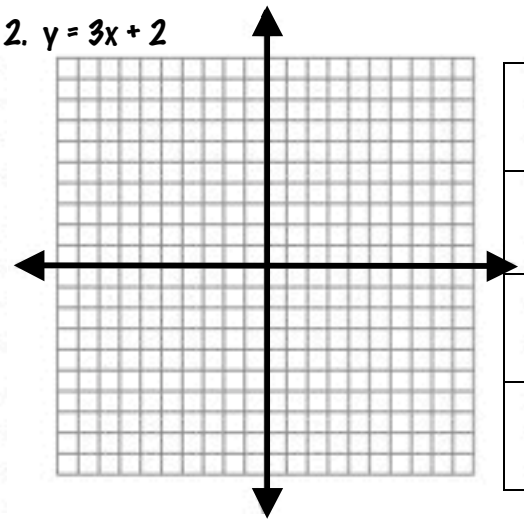

$y = 3x + 2$

x	y
-2	
0	
2	

3.

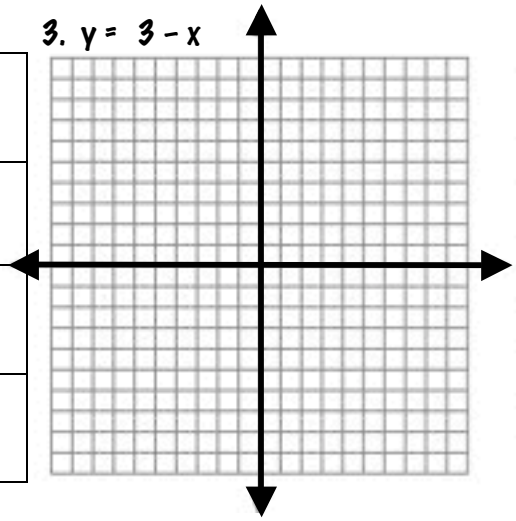

$y = 3 - x$

x	y
-2	
0	
2	

4.

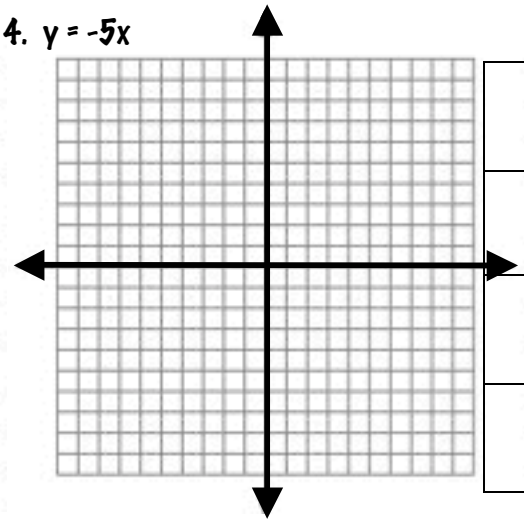

$y = -5x$

x	y
-2	
0	
2	

5.

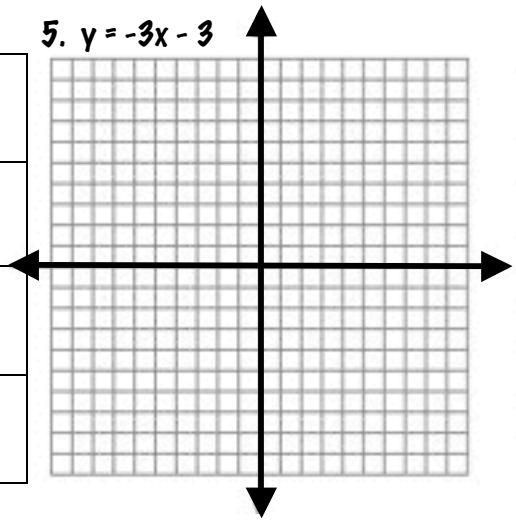

$y = -3x - 3$

x	y
-2	
0	
2	

6.

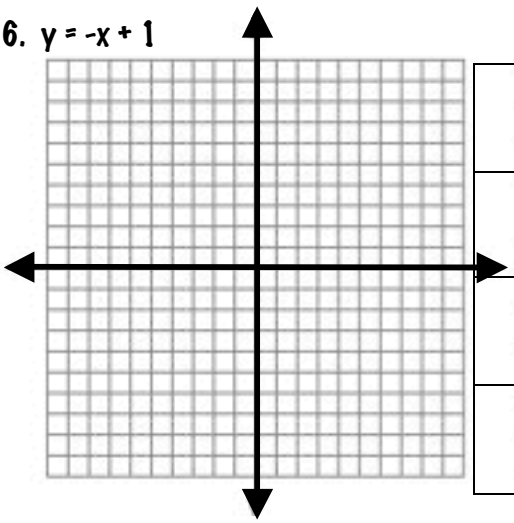

$y = -x + 1$

x	y
-2	
0	
2	

Tier 2 Day 1

Name_____Date_____Hour_____

Show your work on a separate sheet of paper.

Graph the following lines with a table.

7. y = 3

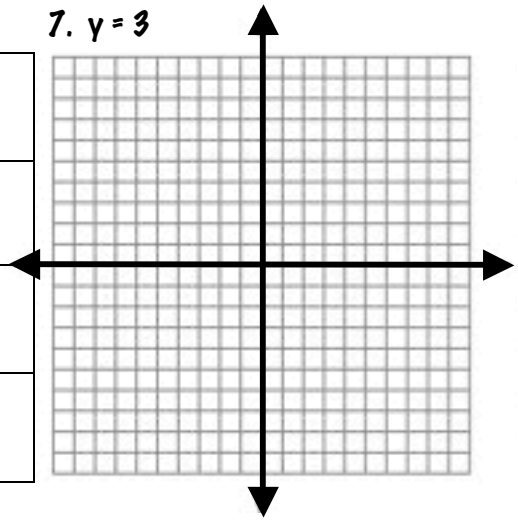

x	y

8. x = -6

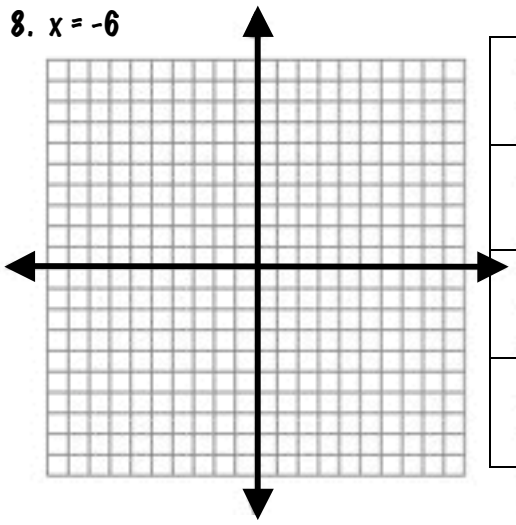

x	y

9. x = 0

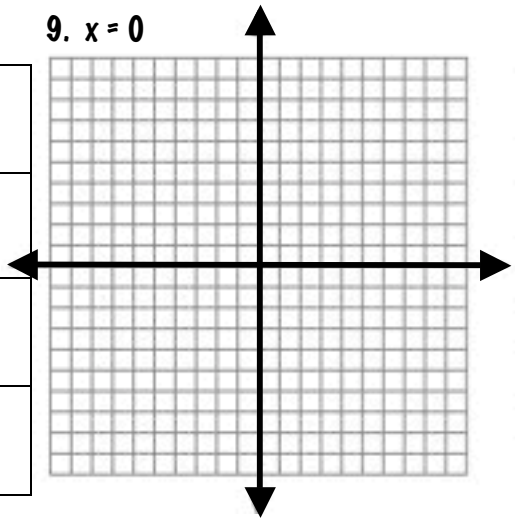

x	y

10. y = -8

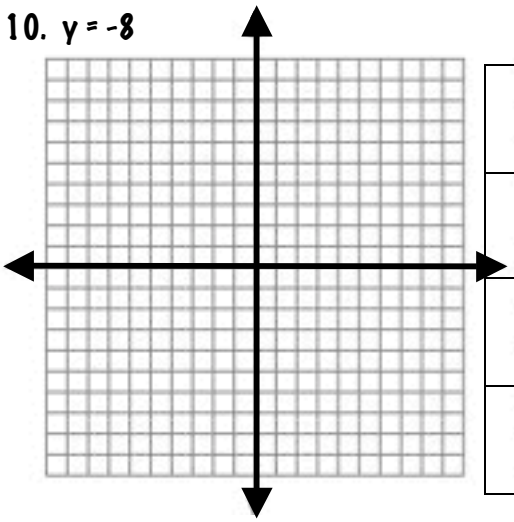

x	y